STUDENT HANDOUT FOR *THROUGH THE LOOKING GLASS*

SIEMENS STEM DAY | Science Technology Engineering Math

Name _____ **Date** _____

Describe what happens to light when it passes through the prism.

Draw your observations of different light sources as seen through the spectroscope below. Write the name of the light source on the line below the square.

_____ _____

_____ _____

SIEMENS | Foundation Discovery EDUCATION
www.siemensscienceday.com